# GCSE MATHEMATICS

S21-C300

## Non-Calculator Assessment Resource H

Foundation Tier

## Formula list

*Area and volume formulae*

Where $r$ is the radius of the sphere or cone, $l$ is the slant height of a cone and $h$ is the perpendicular height of a cone:

Curved surface area of a cone = $\pi r l$

Surface area of a sphere = $4\pi r^2$

Volume of a sphere = $\frac{4}{3}\pi r^3$

Volume of a cone = $\frac{1}{3}\pi r^2 h$

*Kinematics formulae*

Where $a$ is constant acceleration, $u$ is initial velocity, $v$ is final velocity, $s$ is displacement from the position when $t = 0$ and $t$ is time taken:

$$v = u + at$$

$$s = ut + \frac{1}{2}at^2$$

$$v^2 = u^2 + 2as$$

**1.**

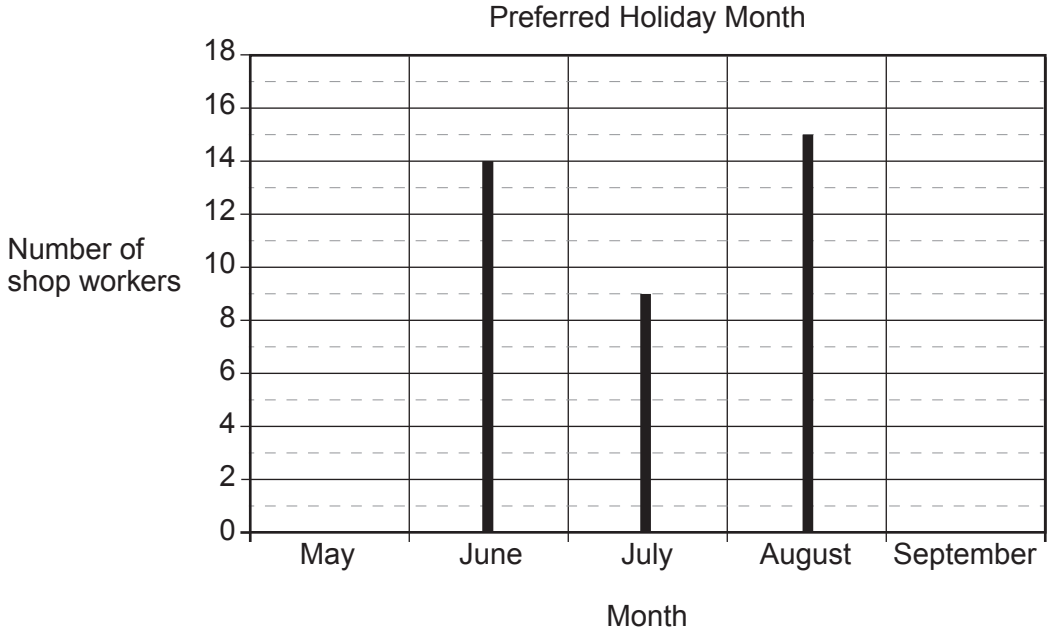

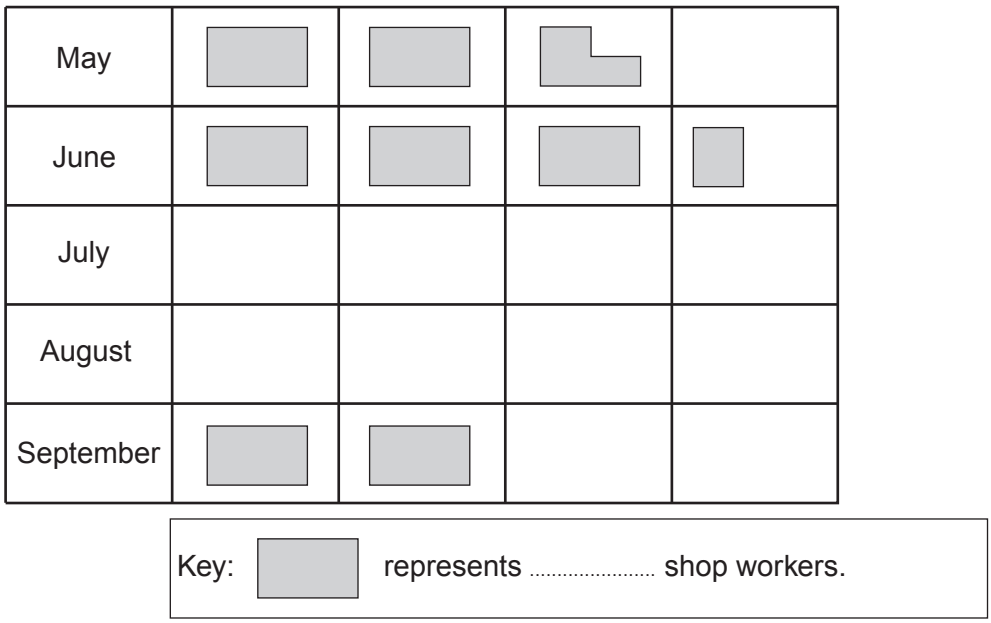

Some workers in a large shop were asked to choose the month in which they would like to take a holiday.
Each worker chose a month from May to September.
The vertical line graph and pictogram each show the results for three of the five months.

*(a)* Complete the vertical line graph, pictogram and key. [3]

.....

.....

*(b)* How many shop workers were asked? [1]

.....

.....

*(c)* Write down the modal month. [1]

.....

**2.** The timetable shows some bus times from Newland to Broadacre.

| Service | X1 | X1 | X1 | X1 | X1 |
|---|---|---|---|---|---|
| Newland bus station | 08:10 | 09:10 | 10:15 | 11:15 | 12:15 |
| St Mary's hospital | 08:17 | 09:17 | 10:22 | 11:22 | 12:22 |
| Highview castle | 08:40 | 09:40 | 10:45 | 11:45 | 12:45 |
| Whiteview shopping centre | 09:09 | 10:09 | 11:14 | 12:14 | 13:14 |
| Broadacre bus station | 09:34 | 10:34 | 11:39 | 12:39 | 13:39 |

*(a)* Sid is meeting his friend at Whiteview shopping centre at 1:30 p.m.

What is the time of the latest bus he can take from Newland bus station? [1]

.....

.....

*(b)* Pam takes the 08:40 bus from **Highview castle** to Broadacre bus station. The bus leaves Highview castle on time, but arrives at Broadacre bus station 15 minutes late.

How many minutes does Pam's journey take? [2]

.....

.....

.....

.....

.....

.....

.....

.....

..... minutes

**3.** Gemma has her kitchen floor tiled.
The pattern is made up of 80 cream tiles and 24 green tiles.

*(a)* Write the ratio of cream tiles to green tiles in its simplest form. [2]

.....

.....

.....

cream tiles : green tiles = ..... : .....

*(b)* Gemma then has her hallway tiled with cream tiles.
For the kitchen **and** hallway, the ratio of cream tiles : green tiles is 19 : 3.

How many cream tiles were used altogether to tile the kitchen **and** hallway? [2]

.....

.....

.....

.....

.....

.....

*(c)* Gemma was quoted £820 to have her kitchen tiled.
Tiling the hallway increased this by 70%.

By how much did her quote increase? [2]

.....

.....

.....

.....

.....

.....

**4.** A town council has 12 wildflower beds.
Meera and Joe count the number of yellow rattle plants in a **different** 1 $m^2$ section of each wildflower bed.

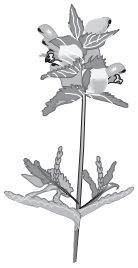

Their results are shown in the scatter diagram.

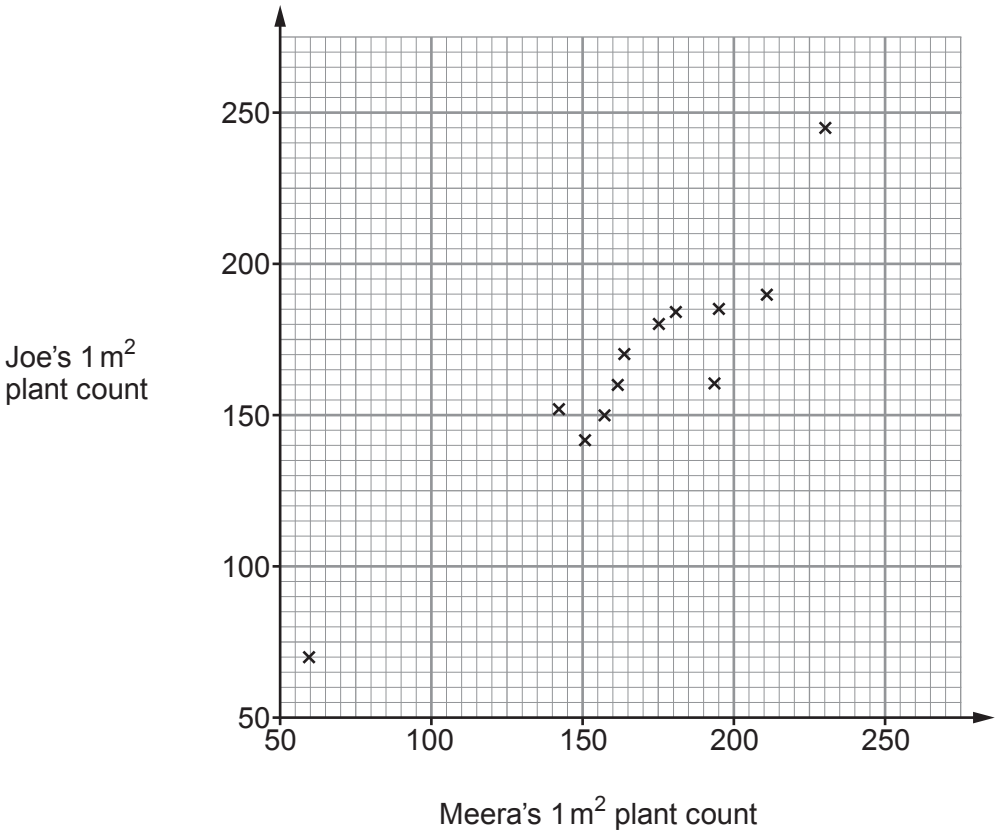


*(a)* In one of the beds, both Meera and Joe counted many more yellow rattle plants than in the other beds.

Calculate the difference between Joe's plant count and Meera's plant count for this bed. [1]

.....

.....

.....

*(b)* In one wildflower bed, Meera counted 60 yellow rattle plants and Joe counted 70. They want to use these values to estimate the total number of yellow rattle plants in this bed.

Meera says,

> We should use 70 to estimate the number of yellow rattle plants in this bed because it is higher.

Joe says,

> It is better if we add our answers together and use the total number of plants in $2\,m^2$ to estimate the number of yellow rattle plants in this bed.

(i) Who is correct?

Meera ☐ Joe ☐

Explain how you decide. [1]

.....

.....

.....

(ii) This wildflower bed has an area of $40\,m^2$.

Use Joe's method to calculate an estimate of the number of yellow rattle plants in this bed. [2]

.....

.....

.....

.....

.....

.....

**5.**

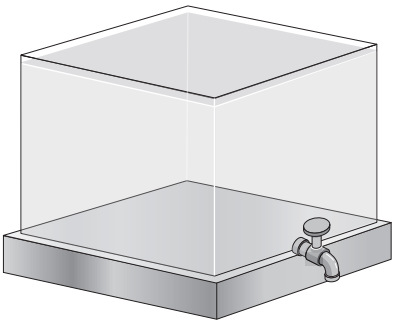

Use: 1 litre = 1000 $cm^3$

A water tank has a tap at the bottom.

The tank is a cuboid with length 110 cm, width 100 cm and height 80 cm.

When the tap is open, water flows from the tap at a constant rate of 20 litres per minute.

The tank is full and at 11:50 the tap is opened.

At what time will the tank be empty? [6]

.....

.....

.....

.....

.....

.....

.....

.....

.....

.....

.....

.....

.....

.....

.....

**6.**

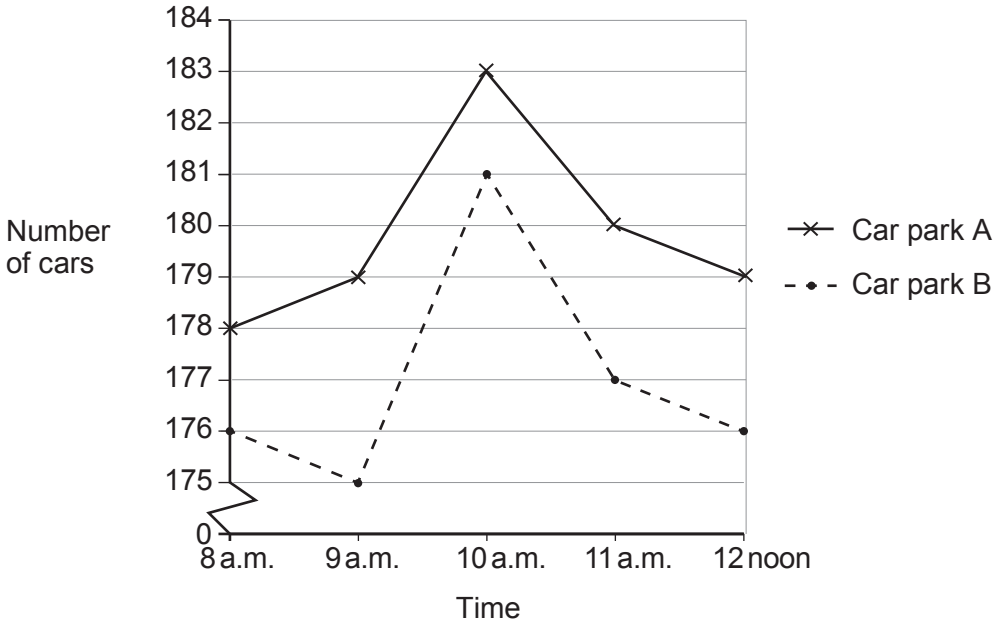

Peter and Paula record the number of cars in each of two airport car parks, A and B, between 8 a.m. and 12 noon one Saturday morning.
This was done to find out if there was a peak time for parking during that period.

The table shows the data they collected.

| Time | 8 a.m. | 9 a.m. | 10 a.m. | 11 a.m. | 12 noon |
|---|---|---|---|---|---|
| Number of cars in car park A | 178 | 179 | 183 | 180 | 179 |
| Number of cars in car park B | 176 | 175 | 181 | 177 | 176 |

Paula draws this graph to represent the data.

Peter says,

"This graph is not sensible as it does not show the data fairly."

*(a)* What has been done in the drawing of the graph that has made Peter think this? [1]

.....

.....

.....

*(b)* What error might this lead to, for people who do not look carefully at the graph? [1]

.....

.....

.....

**7.** Lena makes a fruit drink by mixing orange juice, pineapple juice and sparkling water in the ratio

orange : pineapple : water = 3 : 2 : 7.

*(a)* What fraction of the mix is water? [1]

.....

.....

.....

*(b)* Lena pours 300 ml of her fruit drink into a glass.

How much pineapple juice is in Lena's glass? [2]

.....

.....

.....

..... ml

**8.**

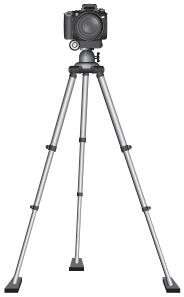

Use:

$$\text{Pressure} = \frac{\text{Force (N)}}{\text{Area (cm}^2\text{)}}$$

A camera is attached to a tripod.
The tripod has 3 legs and stands on horizontal ground.
Each leg exerts the same pressure on the ground.

The tripod has a weight of 34 N.
The camera has a weight of 20 N.

Each foot of the tripod is a rectangle with length 3 cm and width 2 cm.

Work out the pressure exerted by the tripod and camera on the ground.
You must show all your working. [5]

.....

.....

.....

.....

.....

.....

.....

.....

.....

.....

Pressure = ..... N/cm$^2$

**9.** *(a)* (i) $xy = 1$

Explain why neither $x$ nor $y$ can be zero. [1]

.....

.....

(ii)

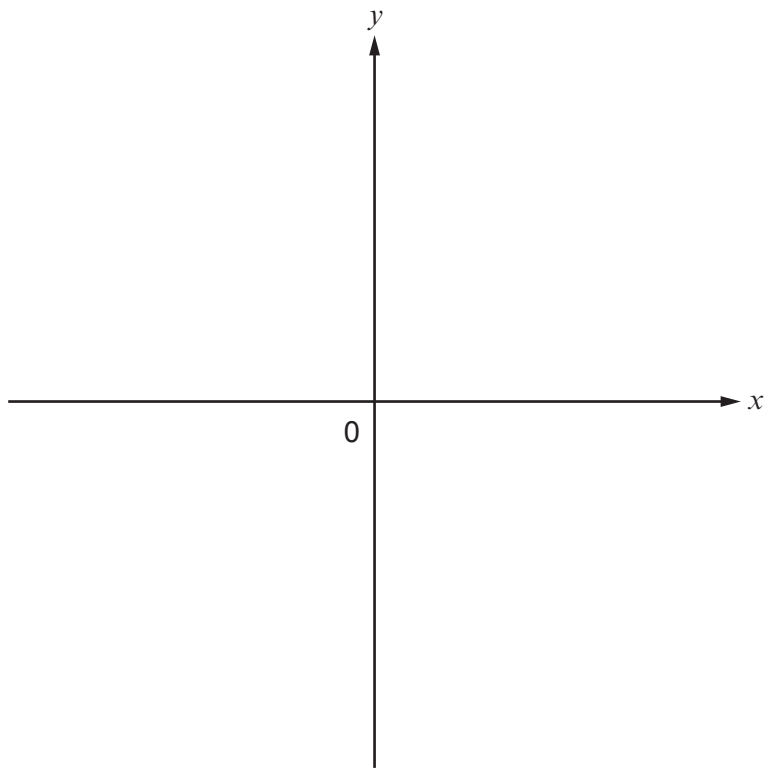

On the axes below, sketch the graph of $y = \frac{1}{x}$. [2]

(iii) Complete this sentence about the graph you have drawn. [1]

The graph shows '$y$ is ..... proportional to $x$'.

*(b)* The variables $V$ and $p$ are connected by the equation $\frac{V}{p^2} = 5$.

Find the value of $V$ when $p$ = 0·1. [2]

.....

.....

.....